Alkene Reactions: Predict the product for the following reactions.

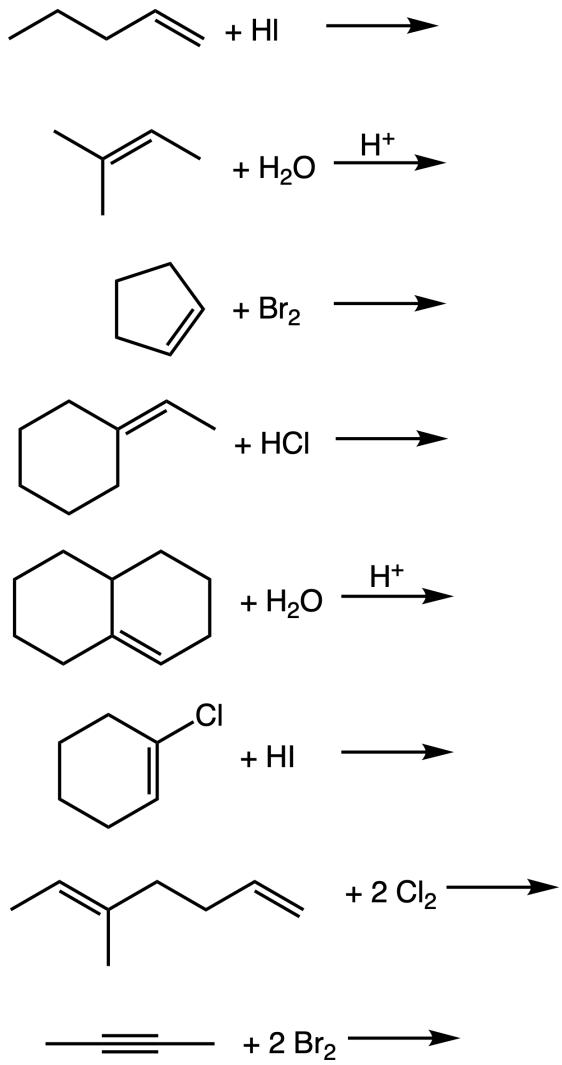

Alkane Reactions: Predict the product for the following reactions.

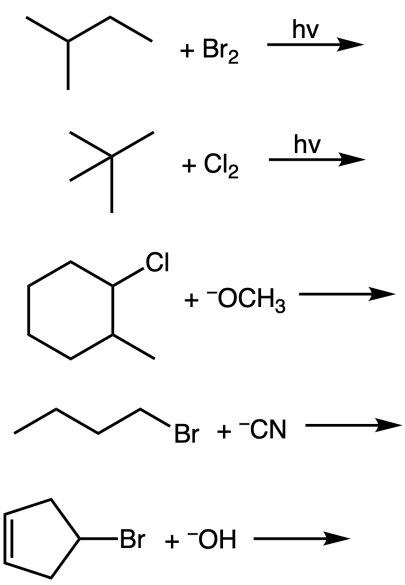

Redox Reactions: Predict the product for the following reactions.

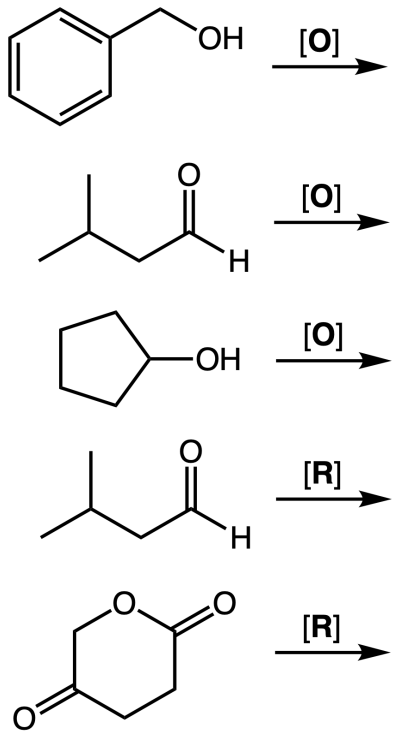

Condensation Reactions: Predict the product for the following reactions.

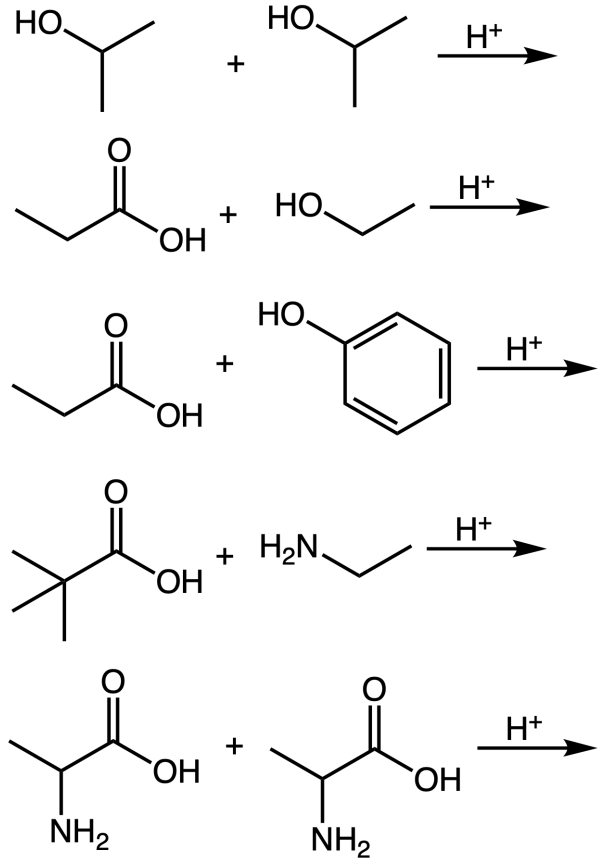