Alkene Reactions: Predict the product for the following reactions.

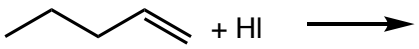

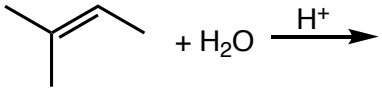

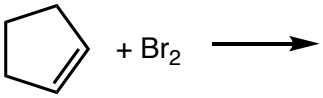

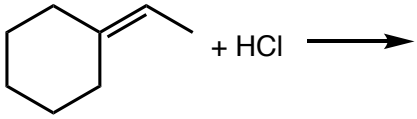

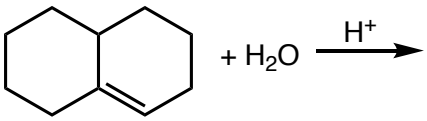

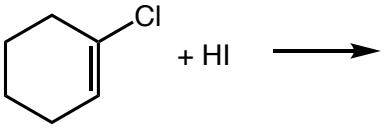

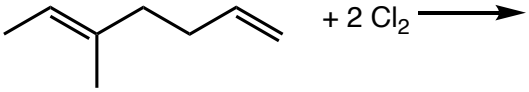

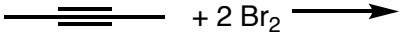

Alkane Reactions: Predict the product for the following reactions.

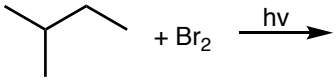

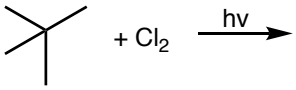

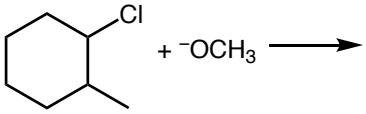

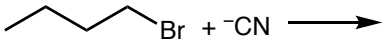

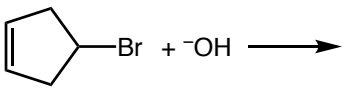

Redox Reactions: Predict the product for the following reactions.

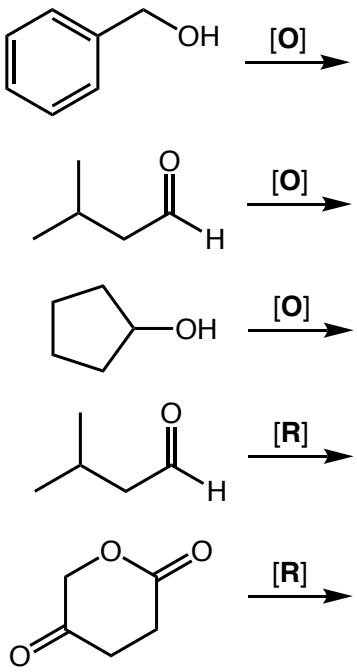

Condensation Reactions: Predict the product for the following reactions.

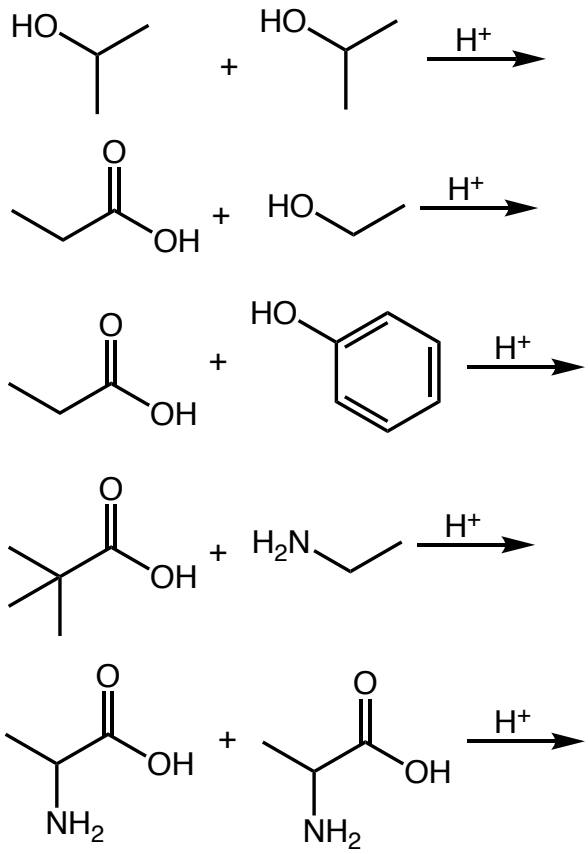